Cut out the cards. Place a peg on the correct answer.

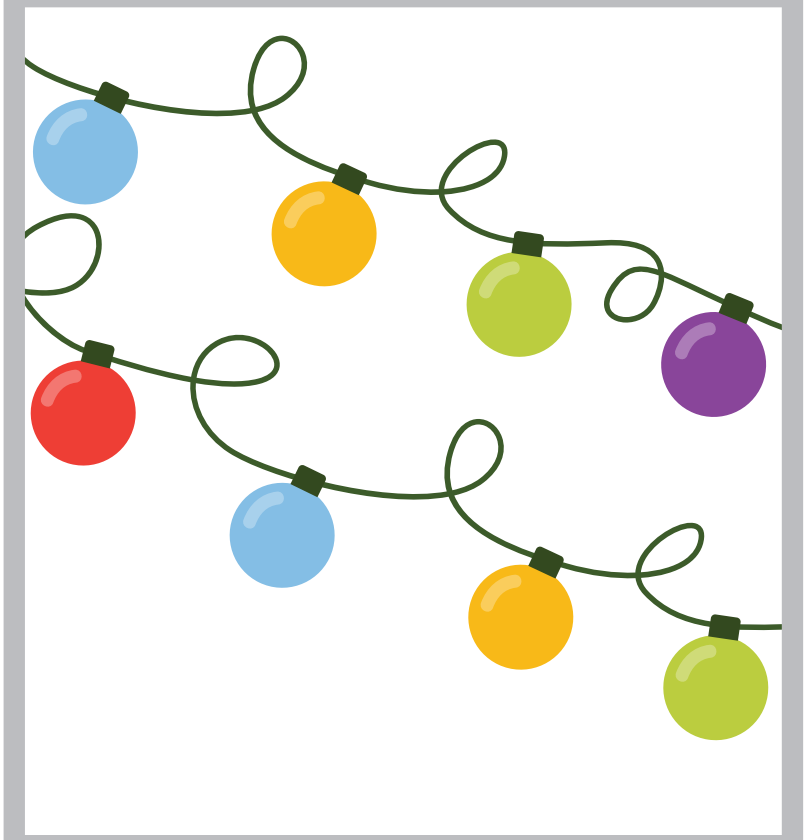

How many Christmas lights can you count?

8	6	7

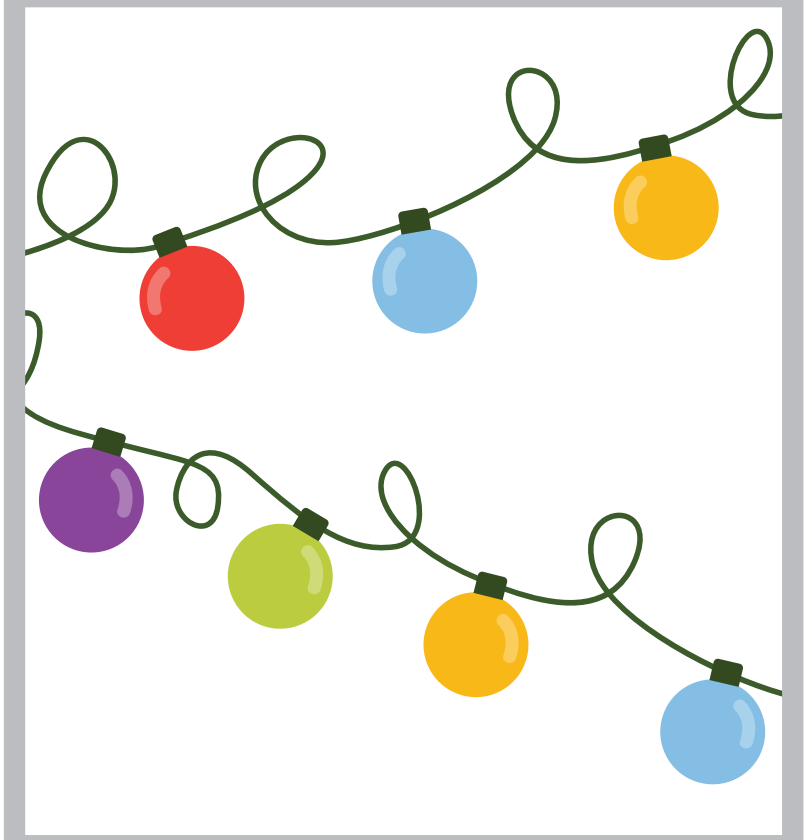

How many Christmas lights can you count?

6	5	7

Cut out the cards. Place a peg on the correct answer.

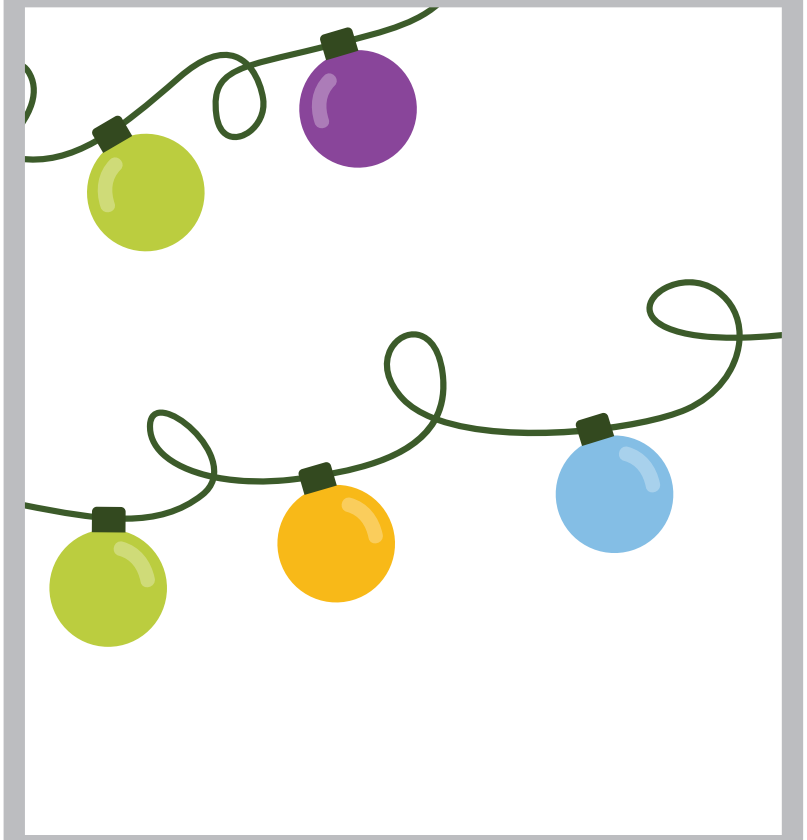

How many Christmas lights can you count?

4	6	5

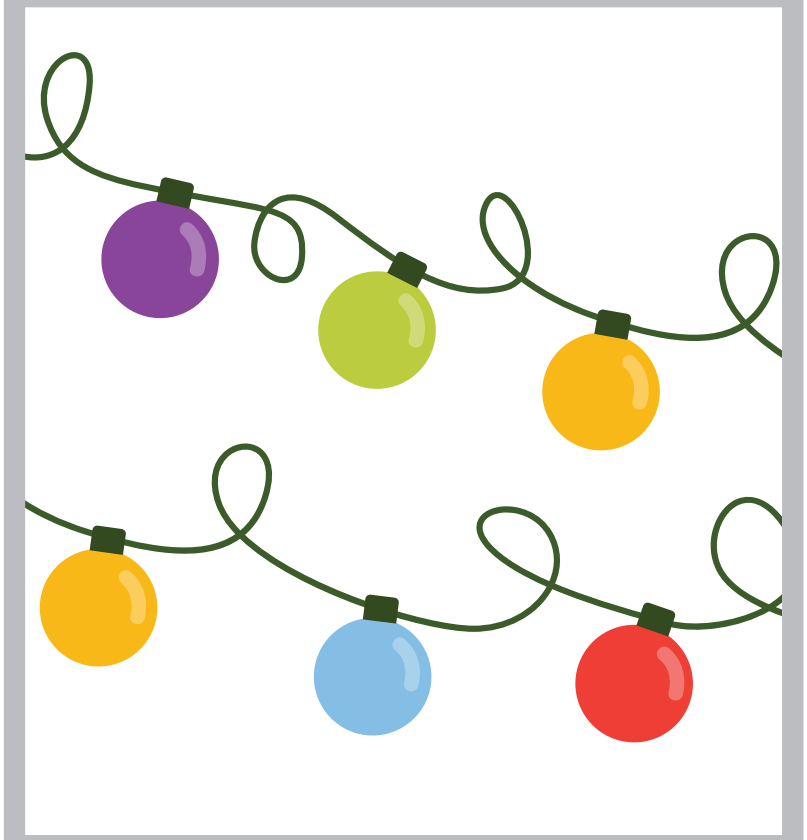

How many Christmas lights can you count?

7	6	8

Cut out the cards. Place a peg on the correct answer.

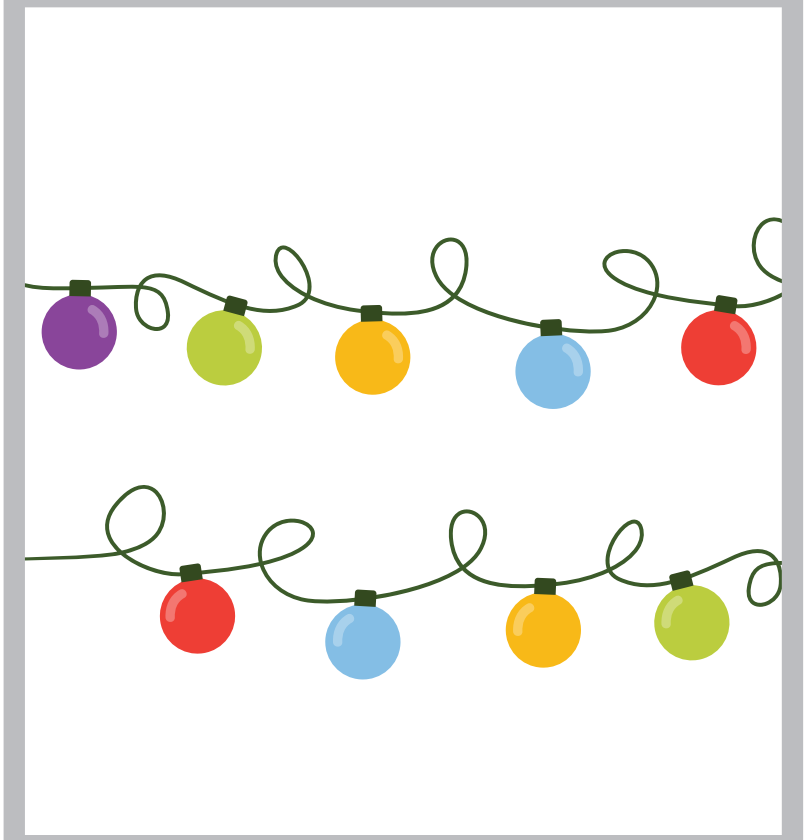

How many Christmas lights can you count?

10	9	8

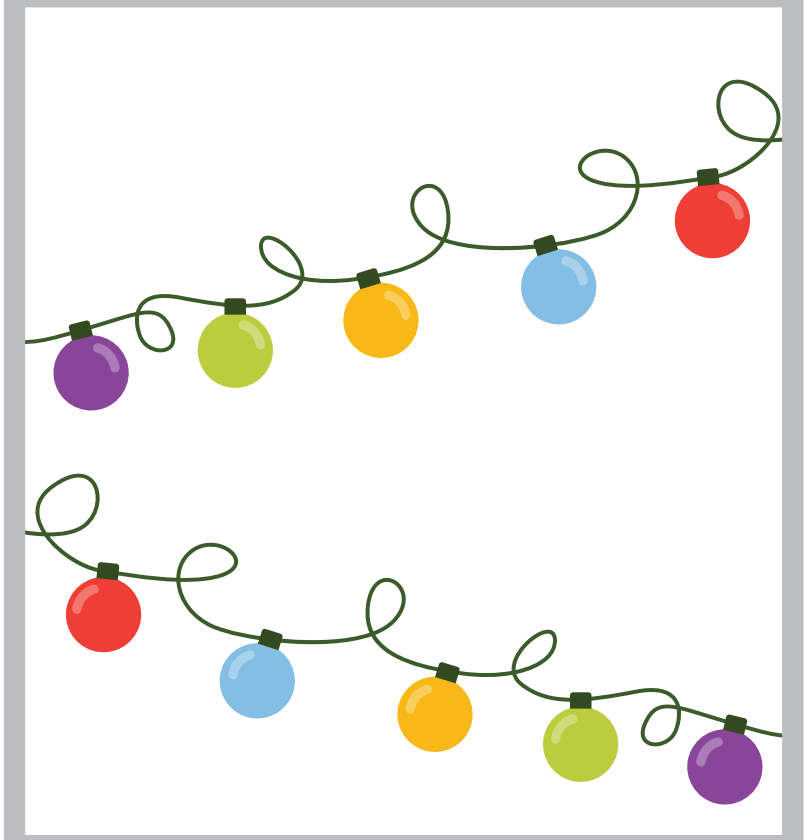

How many Christmas lights can you count?

9	8	7

Cut out the cards. Place a peg on the correct answer.

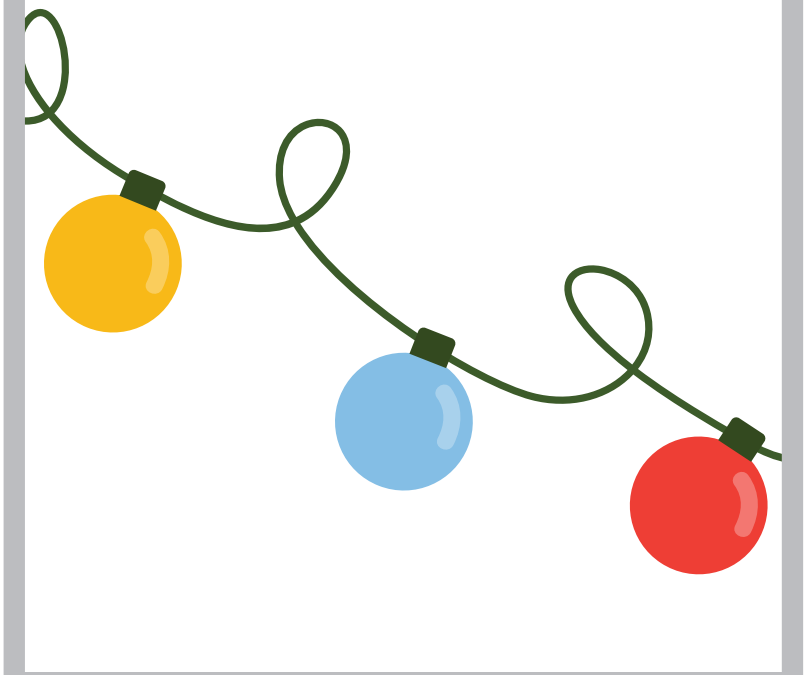

How many Christmas lights can you count?

1	2	3

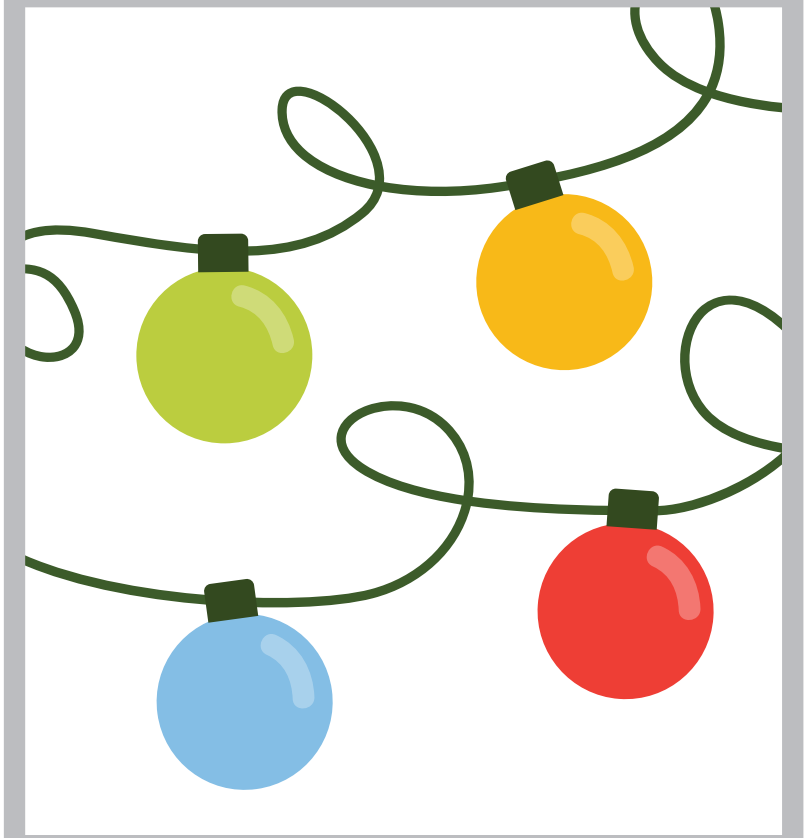

How many Christmas lights can you count?

3	4	5