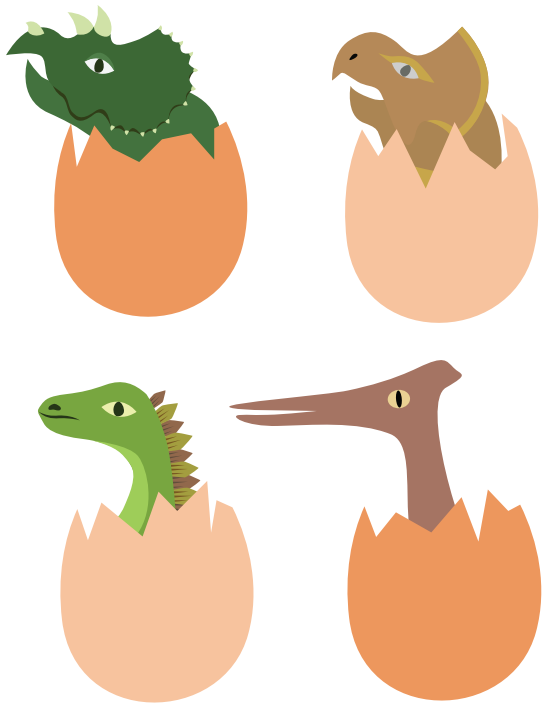

Cut out the cards. Place a peg on the correct answer.

How many dinosaurs can you count?

4	6	7

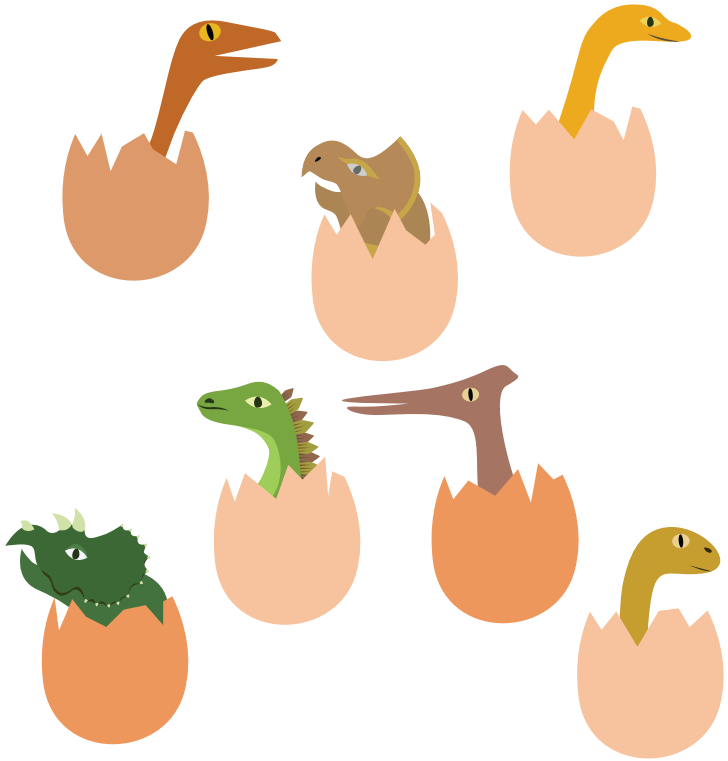

How many dinosaurs can you count?

6	5	7

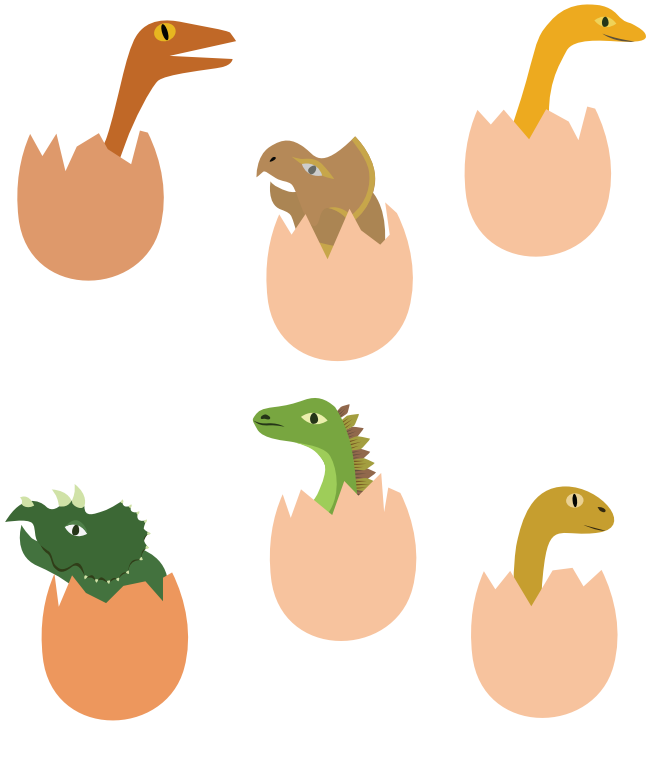

Cut out the cards. Place a peg on the correct answer.

How many dinosaurs can you count?

4	6	5

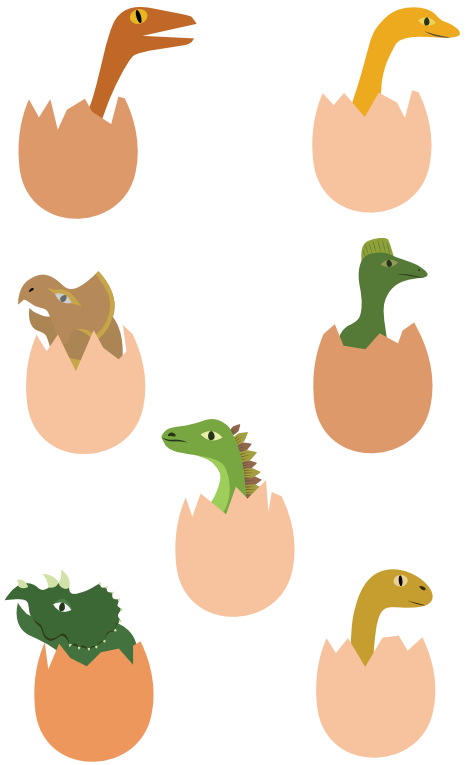

How many dinosaurs can you count?

7	6	8

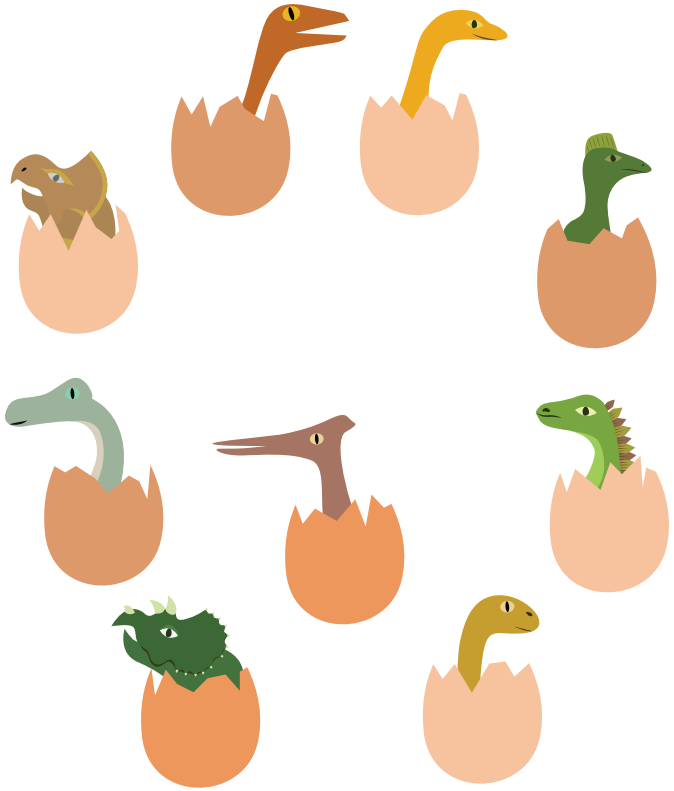

Cut out the cards. Place a peg on the correct answer.

How many dinosaurs can you count?

11	9	8

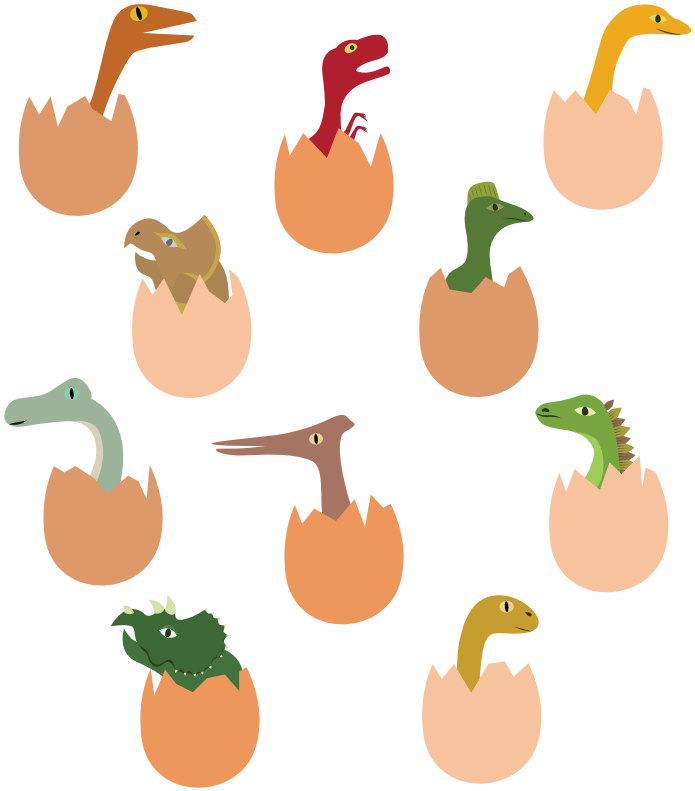

How many dinosaurs can you count?

12	10	11

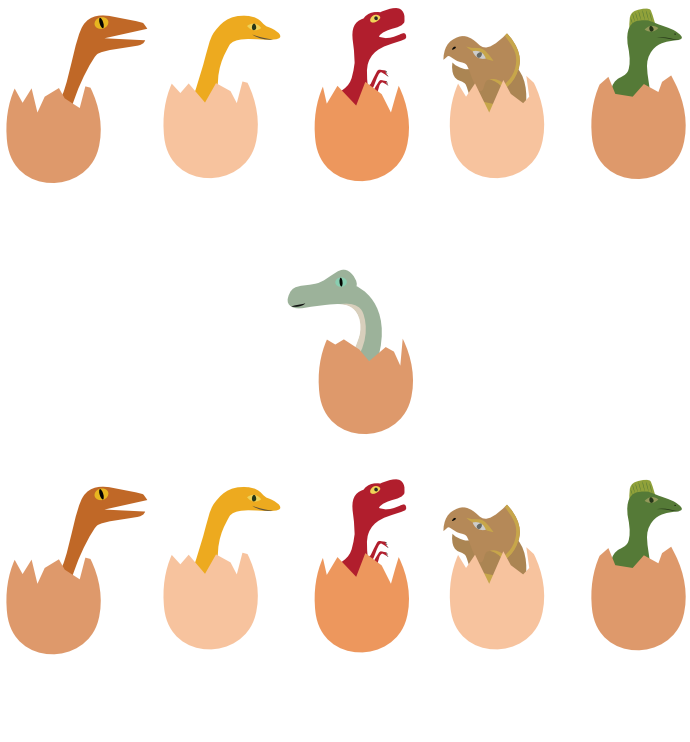

Cut out the cards. Place a peg on the correct answer.

How many dinosaurs can you count?

12	10	11

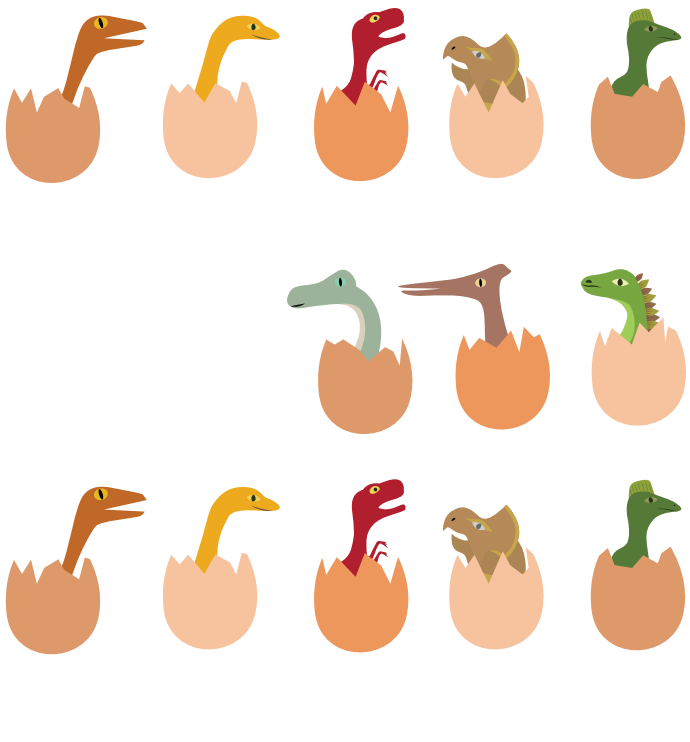

How many dinosaurs can you count?

13	11	14

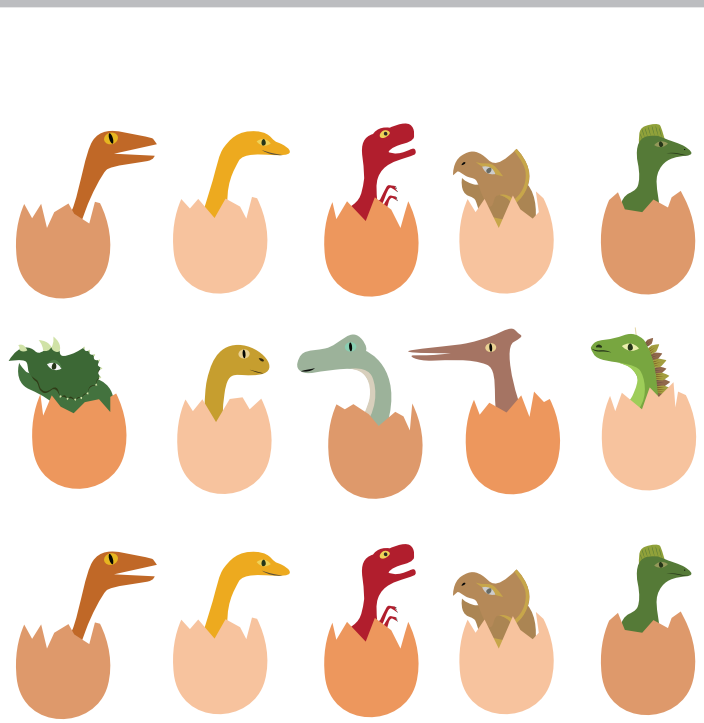

Cut out the cards. Place a peg on the correct answer.

How many dinosaurs can you count?

13	14	15

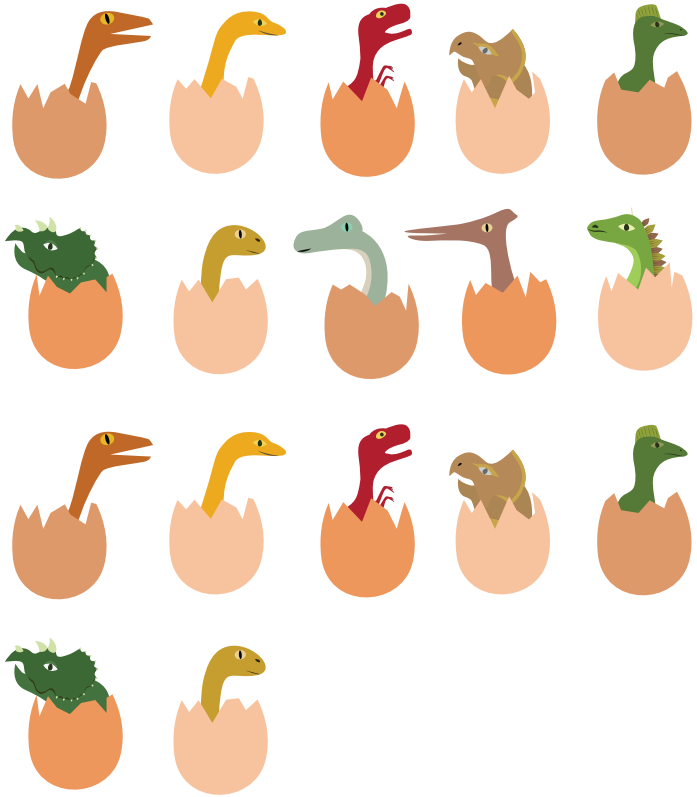

How many dinosaurs can you count?

16	17	20

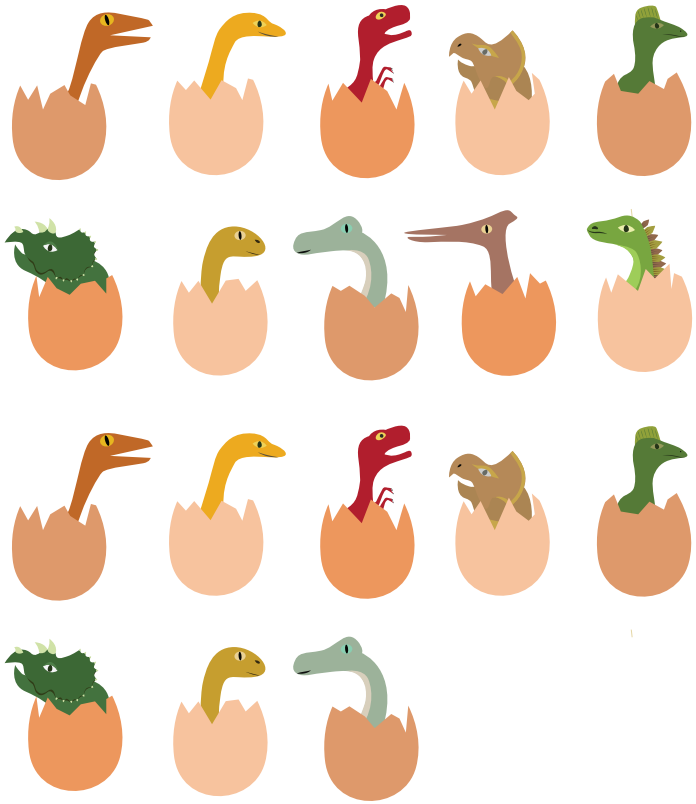

Cut out the cards. Place a peg on the correct answer.

How many dinosaurs can you count?

16	19	18

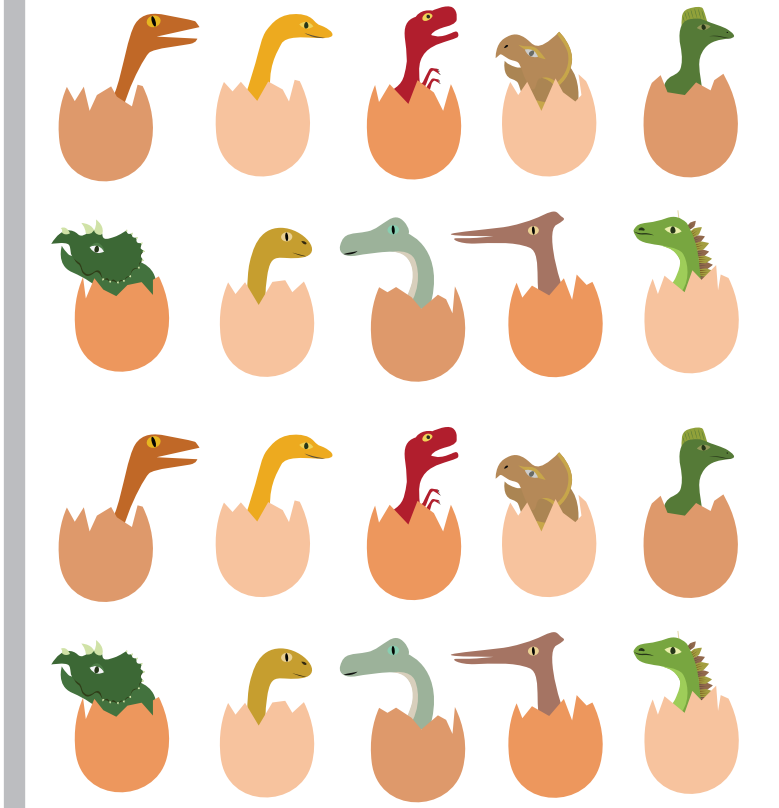

How many dinosaurs can you count?

17	20	19

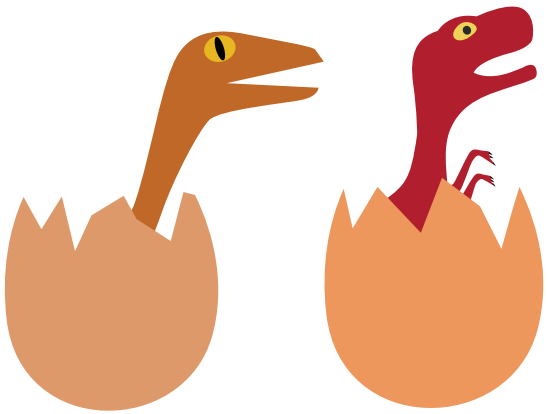

Cut out the cards. Place a peg on the correct answer.

How many dinosaurs can you count?

1	2	3

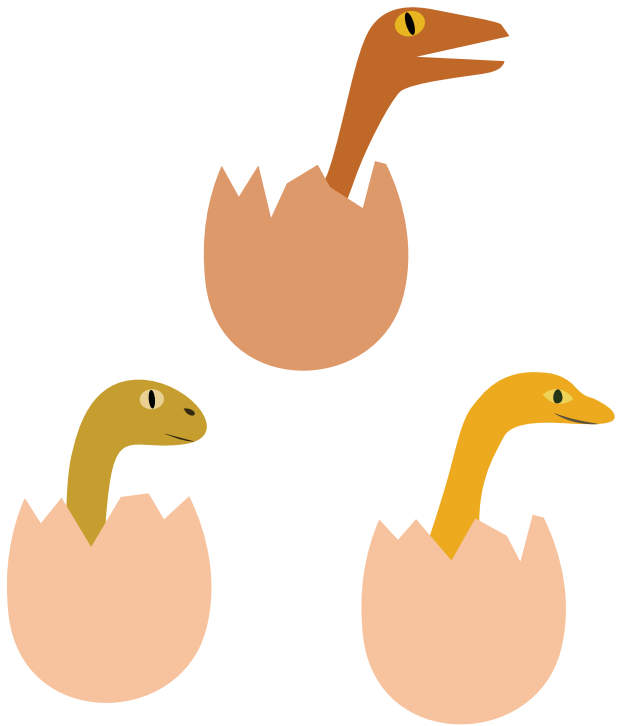

How many dinosaurs can you count?

3	4	5